Key

Cross Sections

Name the 2-dimensional shape that would be created by each cross section.

	Vertical	Horizontal	Diagonal
Rectangular Prism	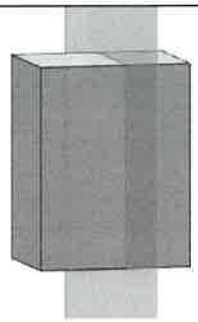 Rectangle	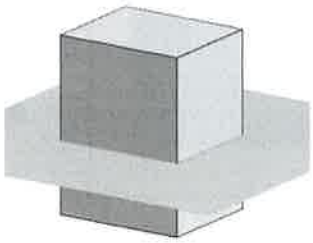 Rectangle	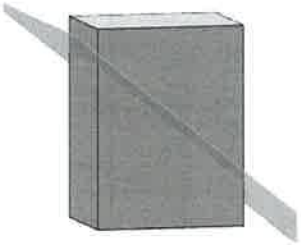 Rectangle
Triangular Prism	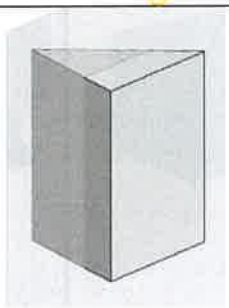 Rectangle	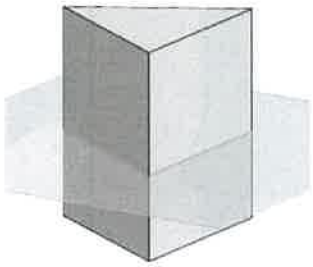 triangle	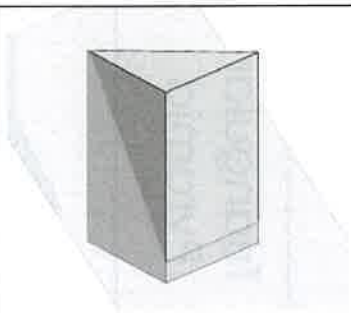 triangle
Cylinder	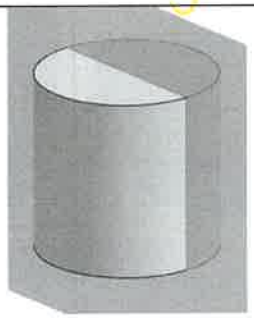 Rectangle	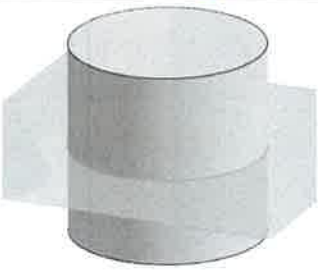 Circle	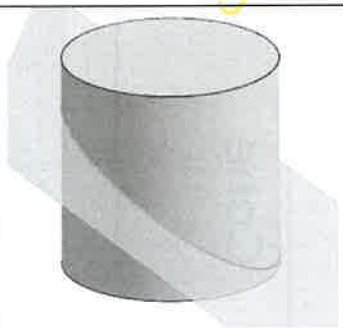 elipse

	Vertical	Horizontal	Diagonal
Rectangular Pyramid	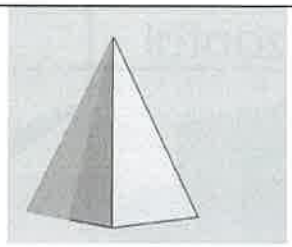 Triangle	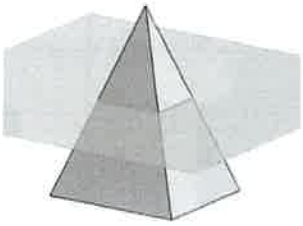 Rectangle	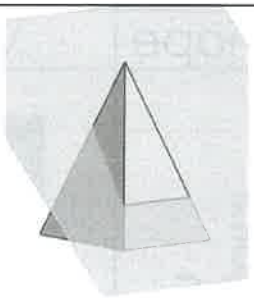 Trapezoid
Triangular Pyramid	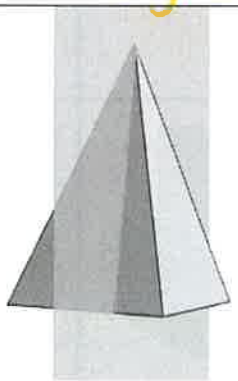 Triangle	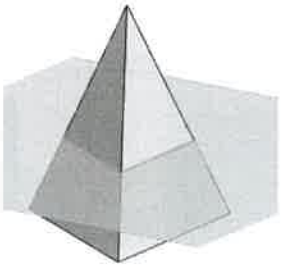 Triangle	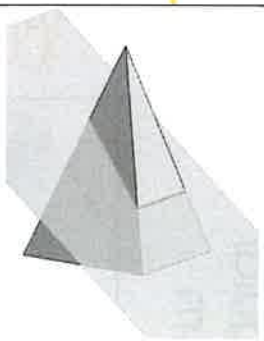 Triangle
Cone	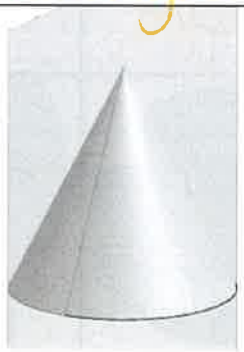 Triangle	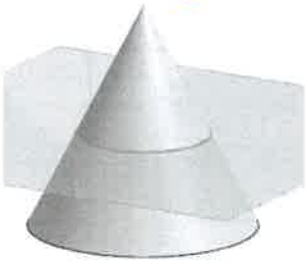 Circle	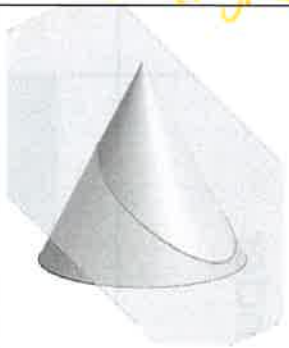 elipse